Mental Maths- click on the picture

Count the spots and find the number

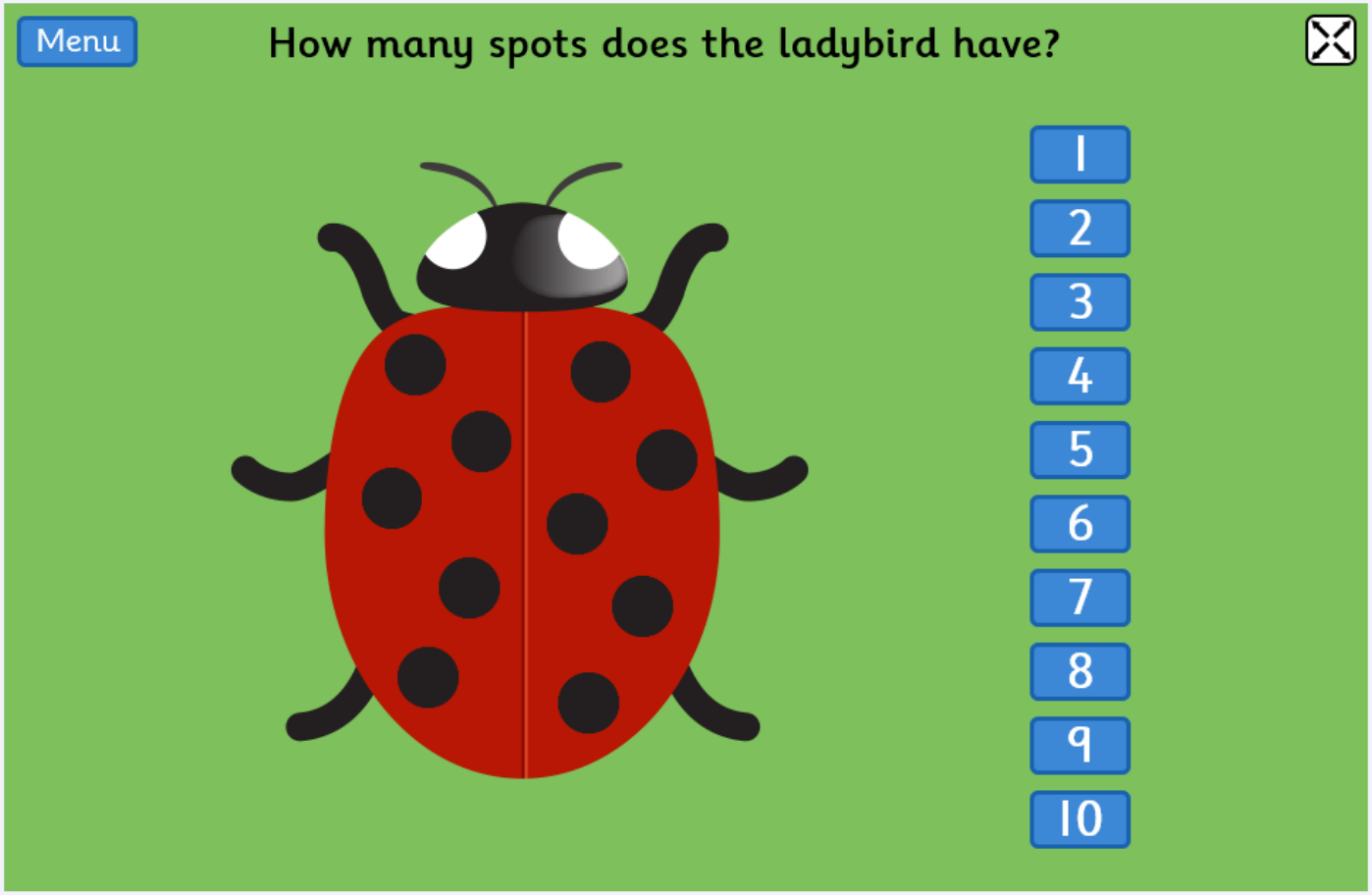

Mental Maths click on the picture

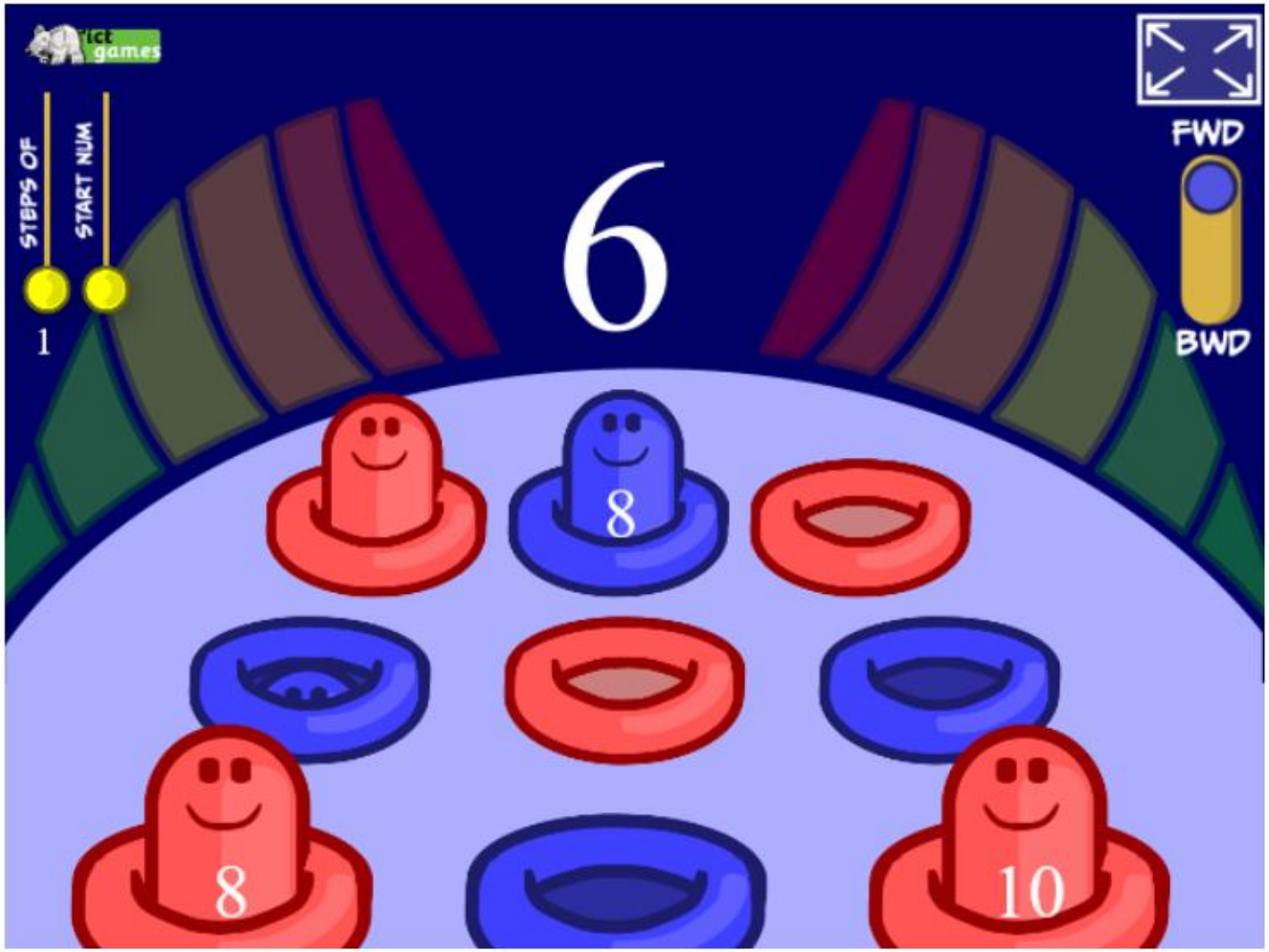

Can you ‘whack’ the number mole that comes next?

Mental Maths

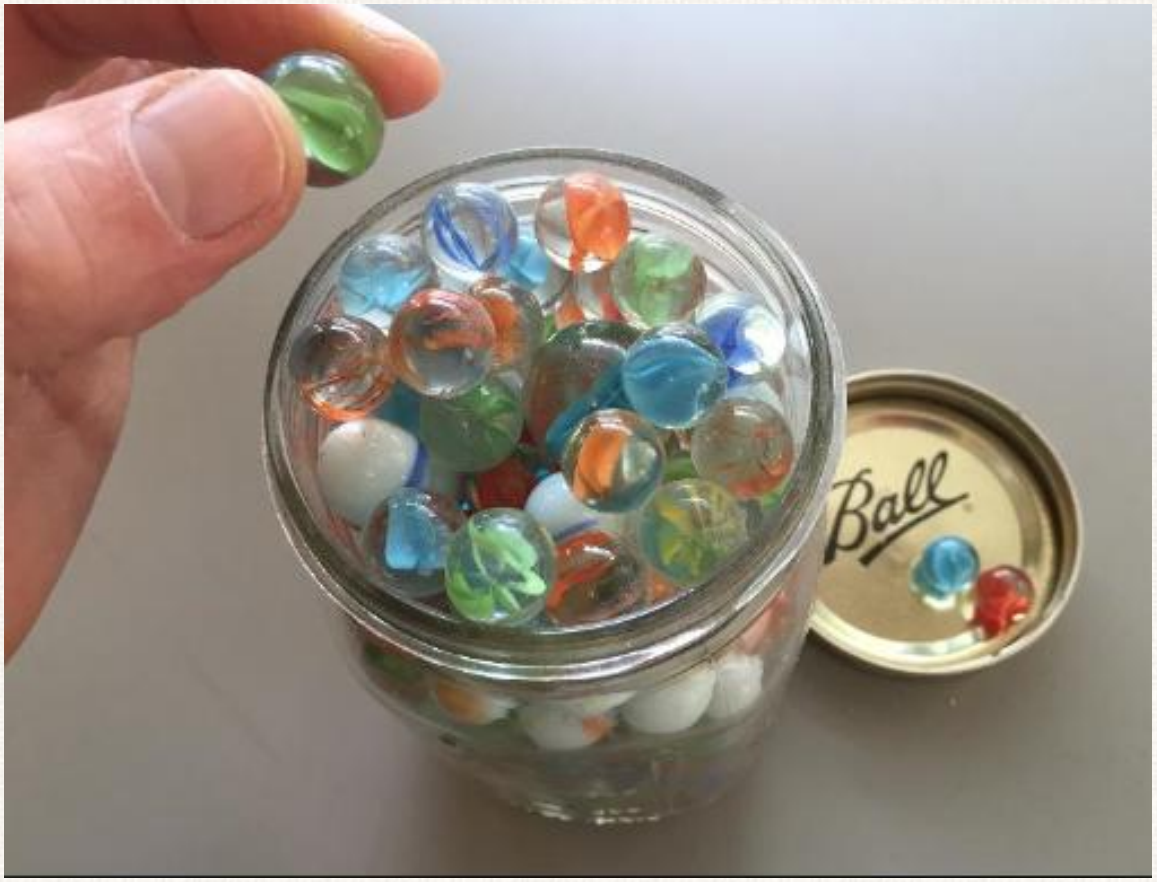

How many gems do you hear dropping into the jar? Eyes closed and listen to the gems drop. How many did your teacher put in this time?

Mental Maths click on the picture

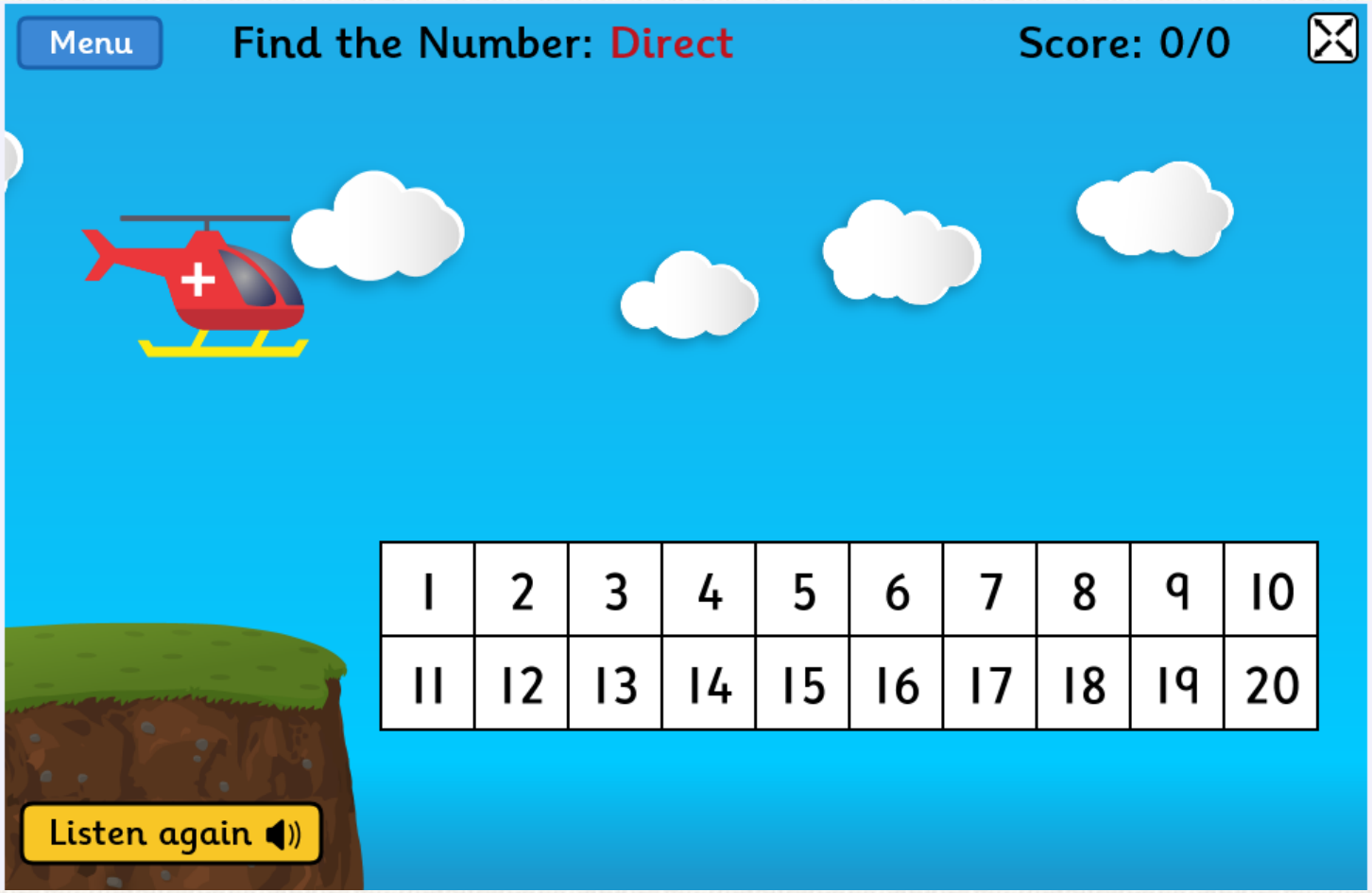

Listen carefully and then find the number

Mental Maths click on the picture

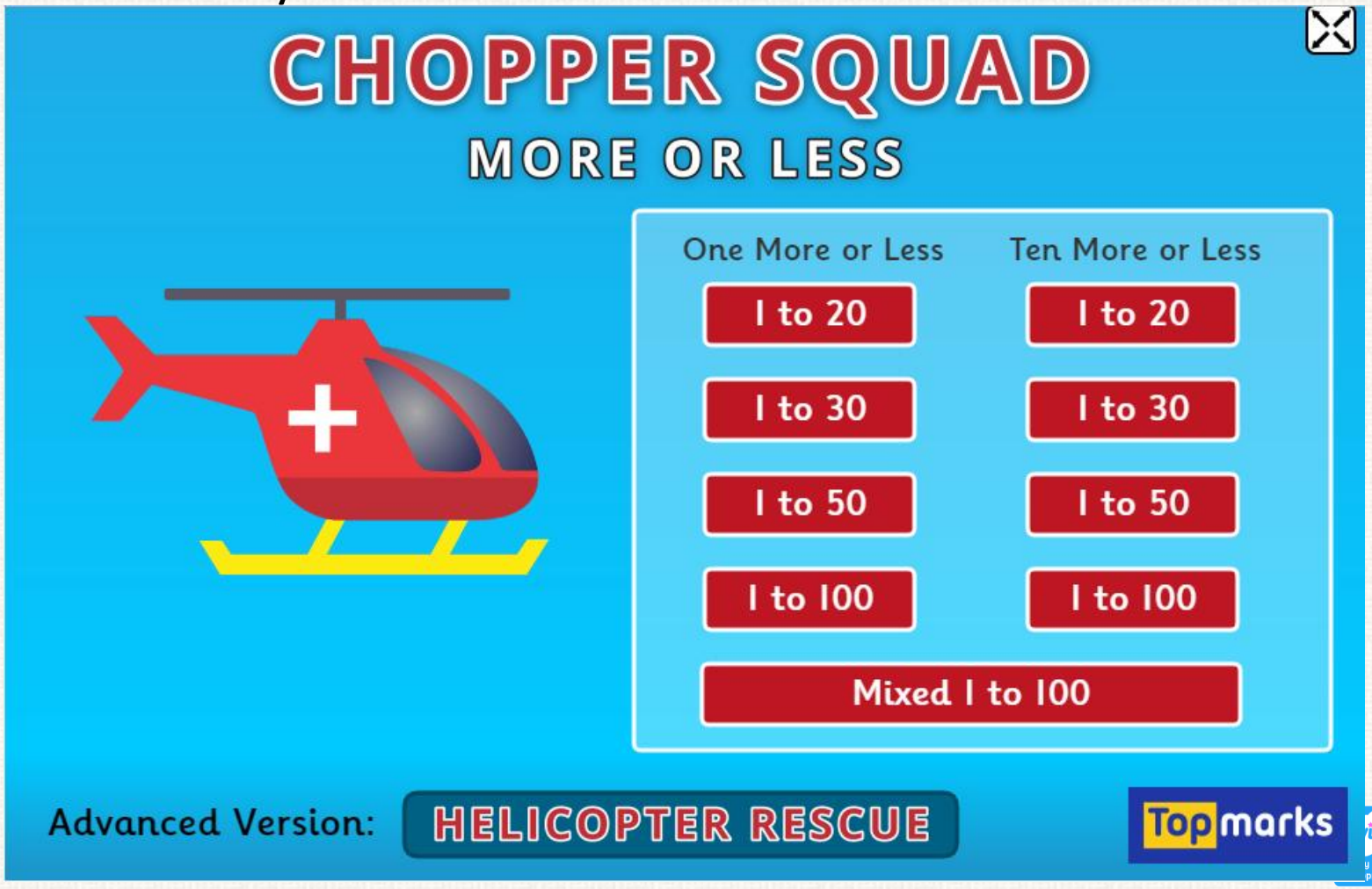

Listen carefully and then find one more or less

Mental Maths click on the picture

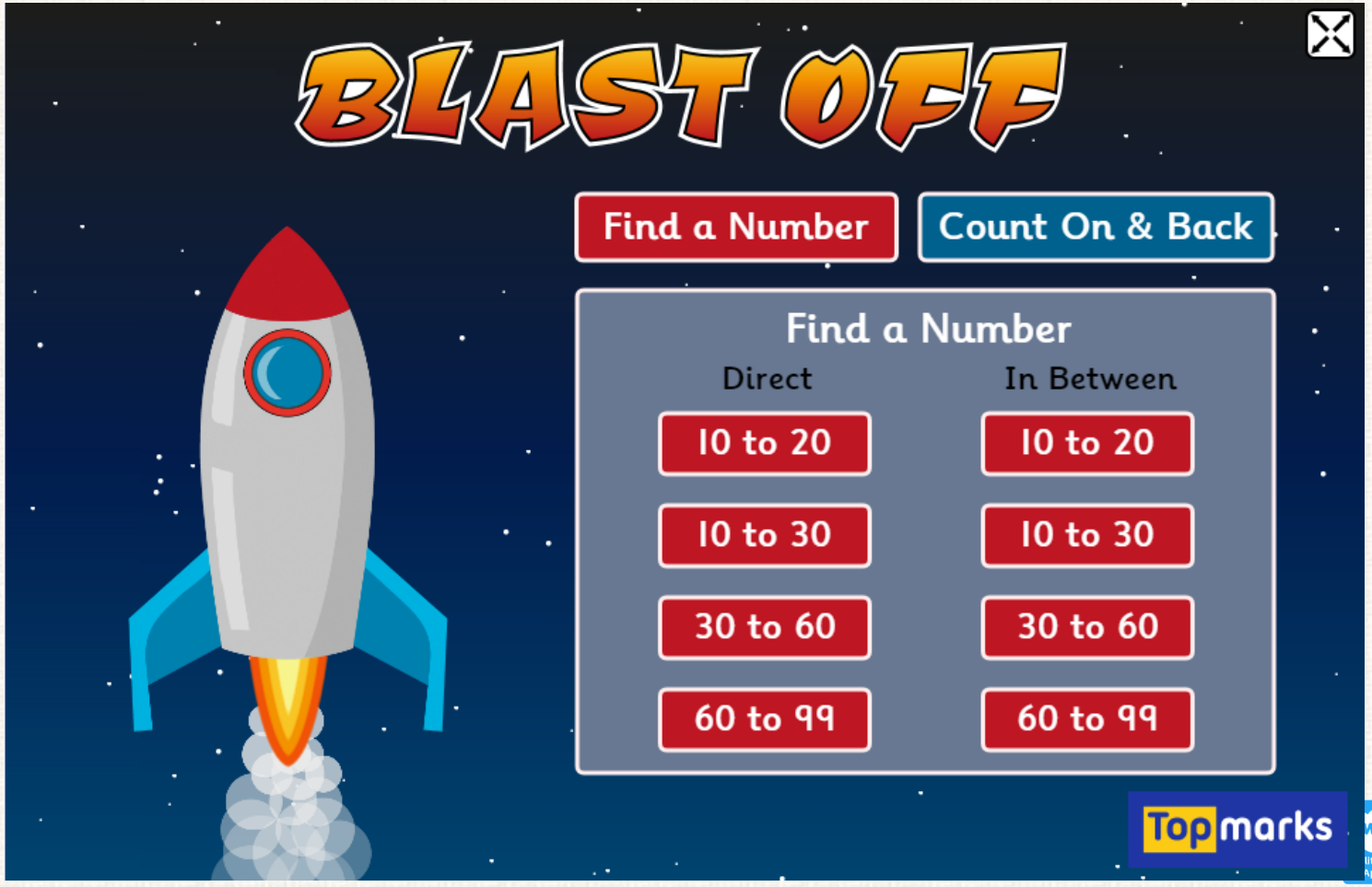

Listen carefully and find a number or use addition and subtraction to count on or back from a number

Mental Maths click on the picture

Complete the repeating pattern

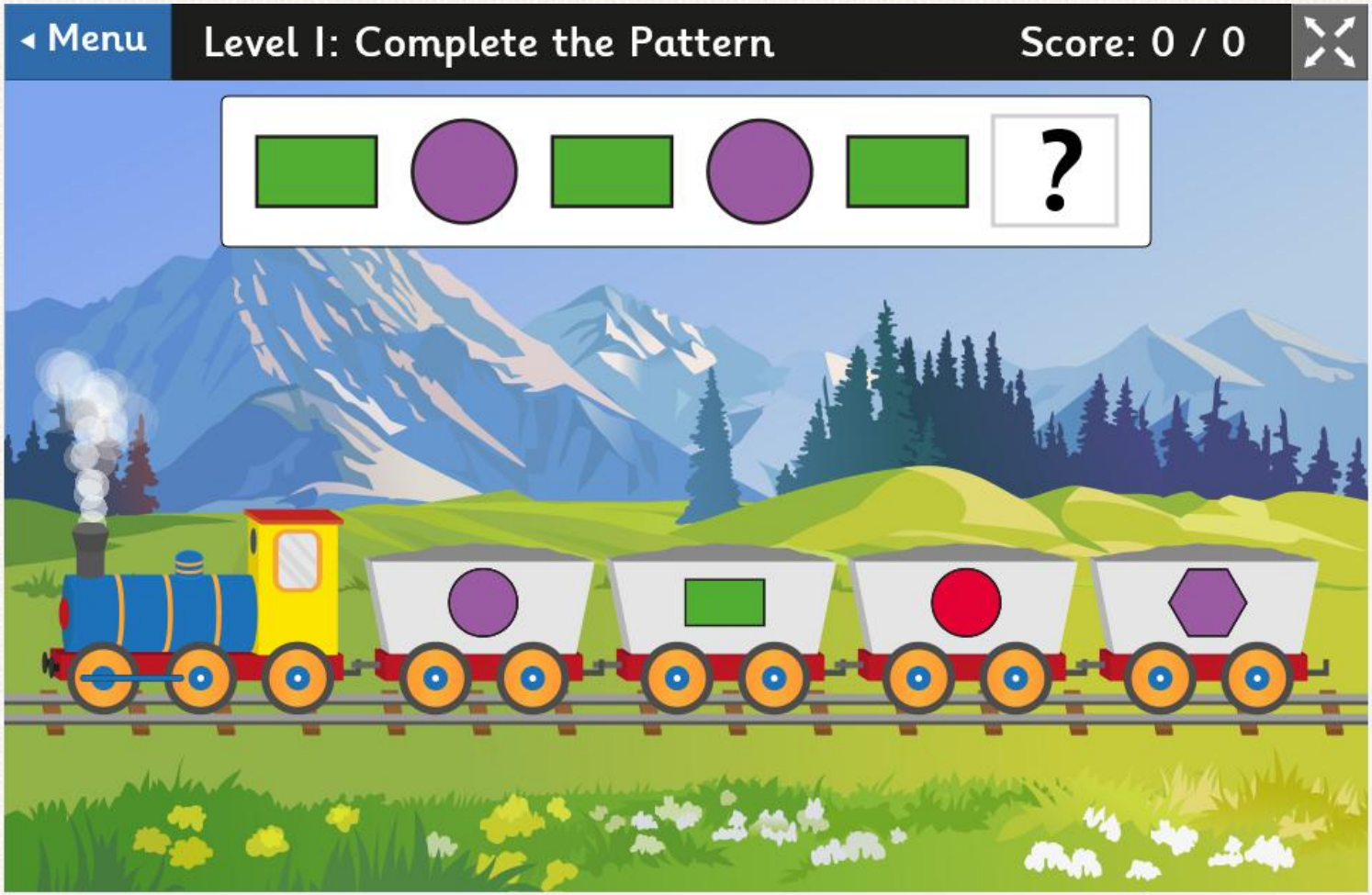

Mental Maths click on the picture

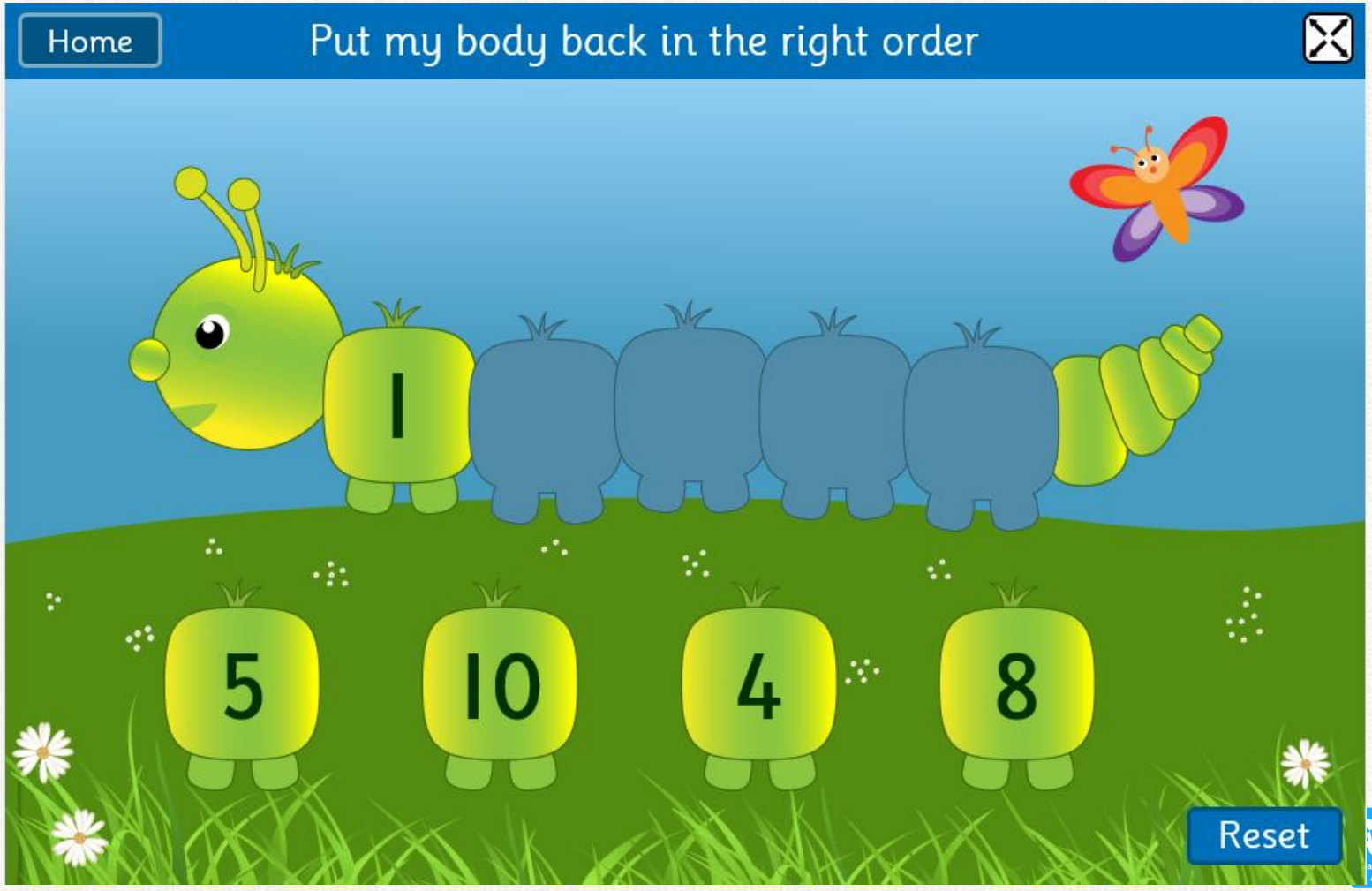

Order the number using the clues you have

Mental Maths click on the picture

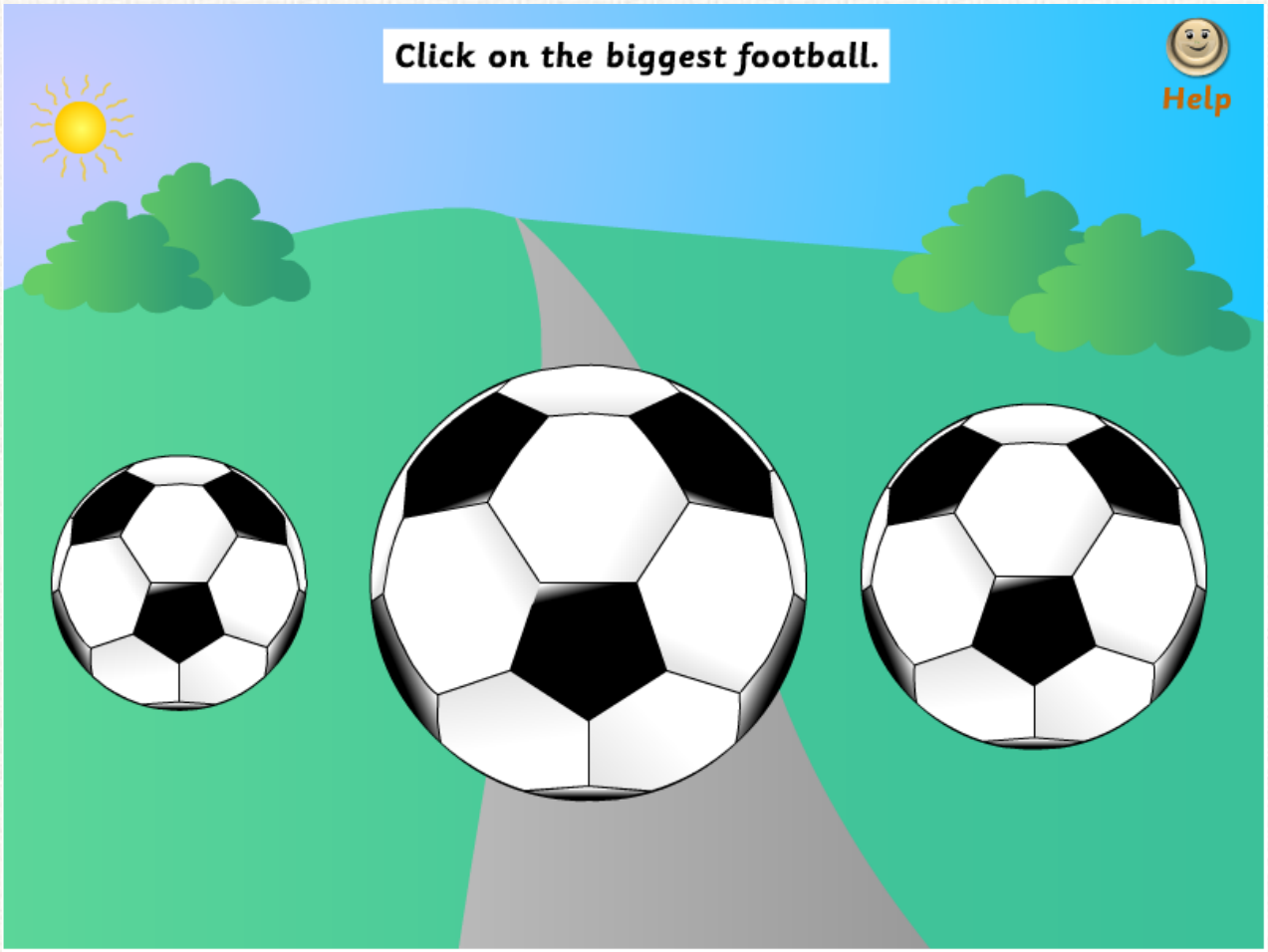

Listen carefully and organise the objects by size

Mental Maths click on the picture

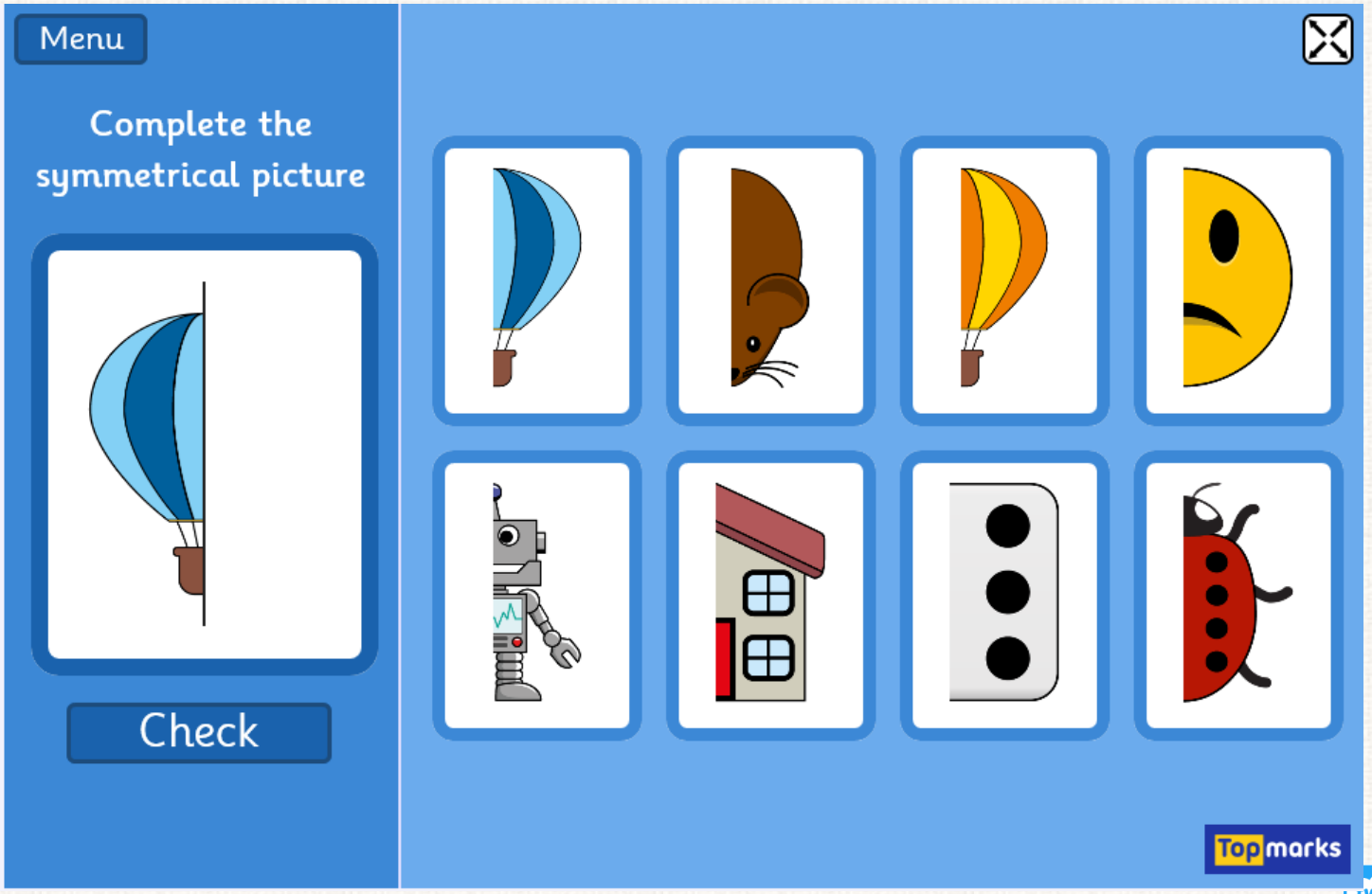

Match the picture using your knowledge of symmetry

Mental Maths click on the picture

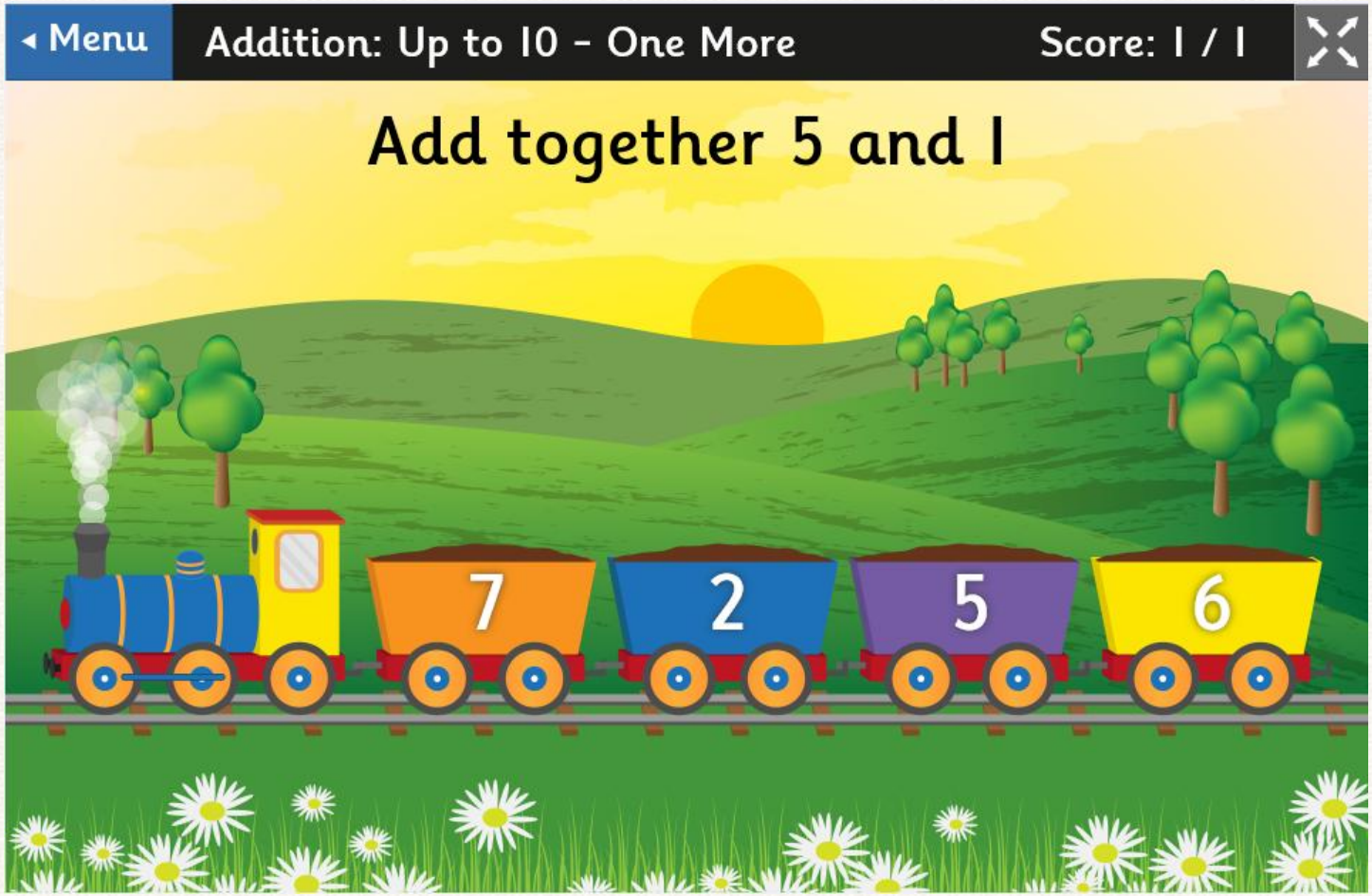

Listen carefully and add the number together

Mental Maths click on the picture

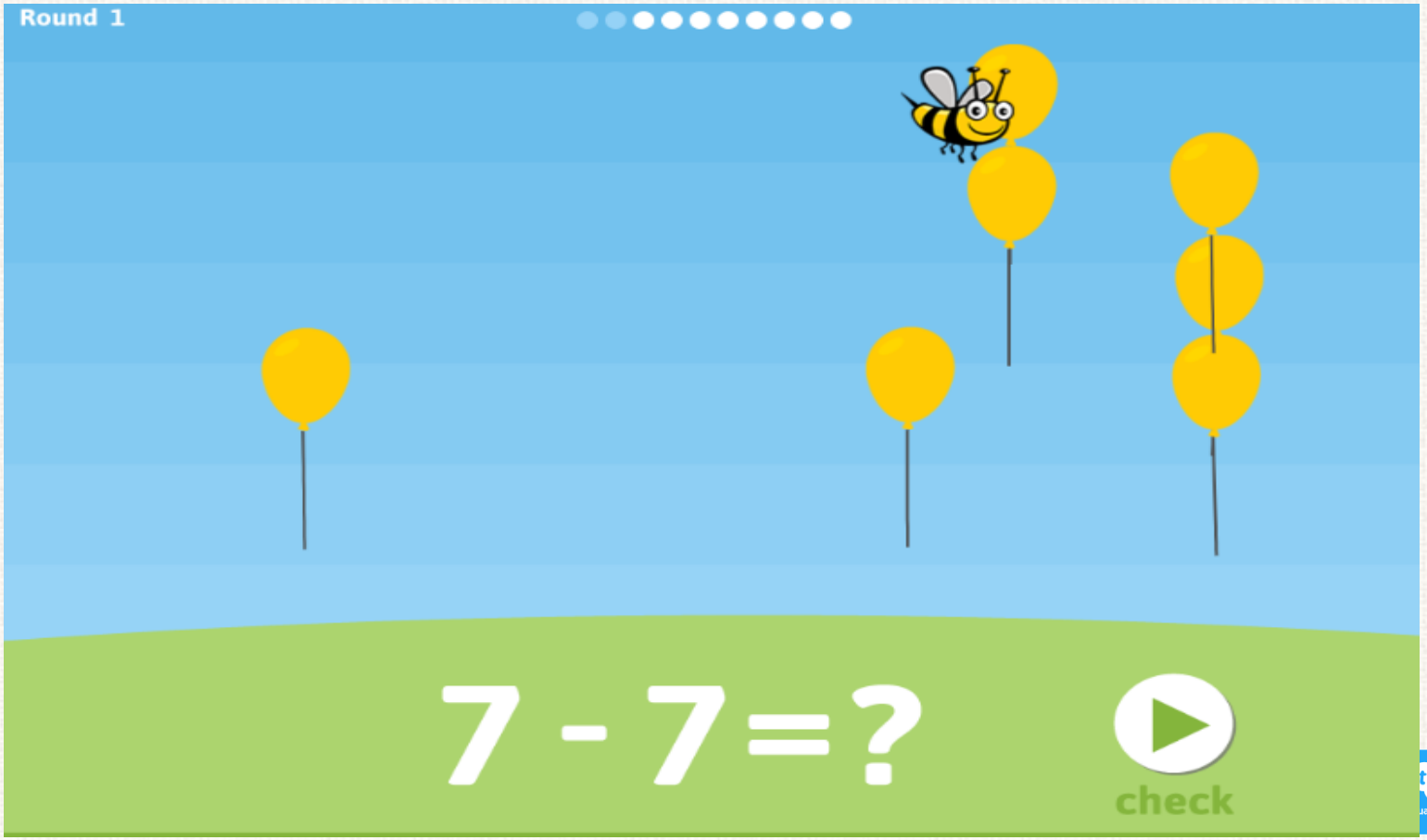

Complete the subtraction number sentence by popping the balloons

Listen to the shape that is being described

Mental Maths: Guess the shape

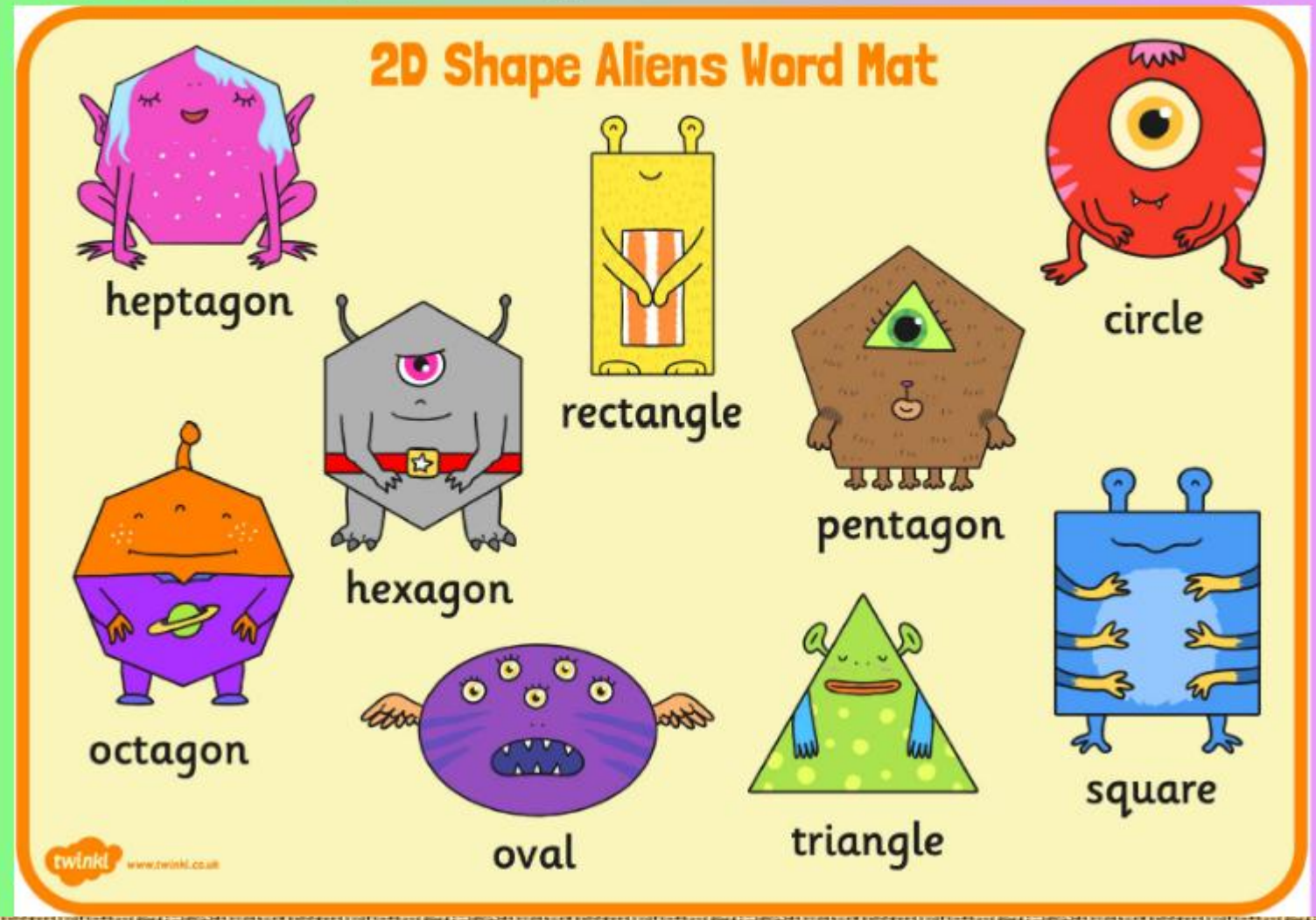

Listen to the clues and see if you can guess which shape it is, have a try yourself!

Mental Maths:

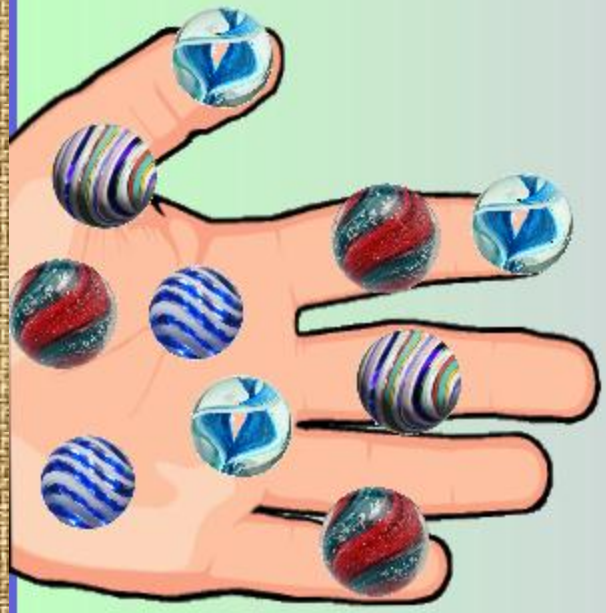

Put some marbles in the jar! Remember we are adding one more. How many if we add one more?

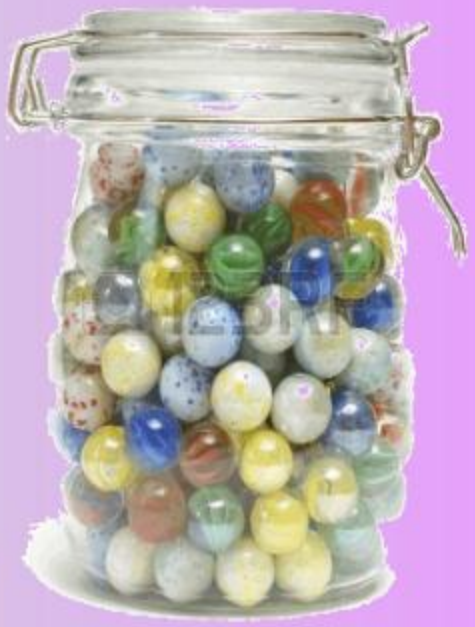

1	2	3	4	5	6	7	8	9	10
one	two	three	four	five	six	seven	eight	nine	ten

Mental Maths: repeated pattern

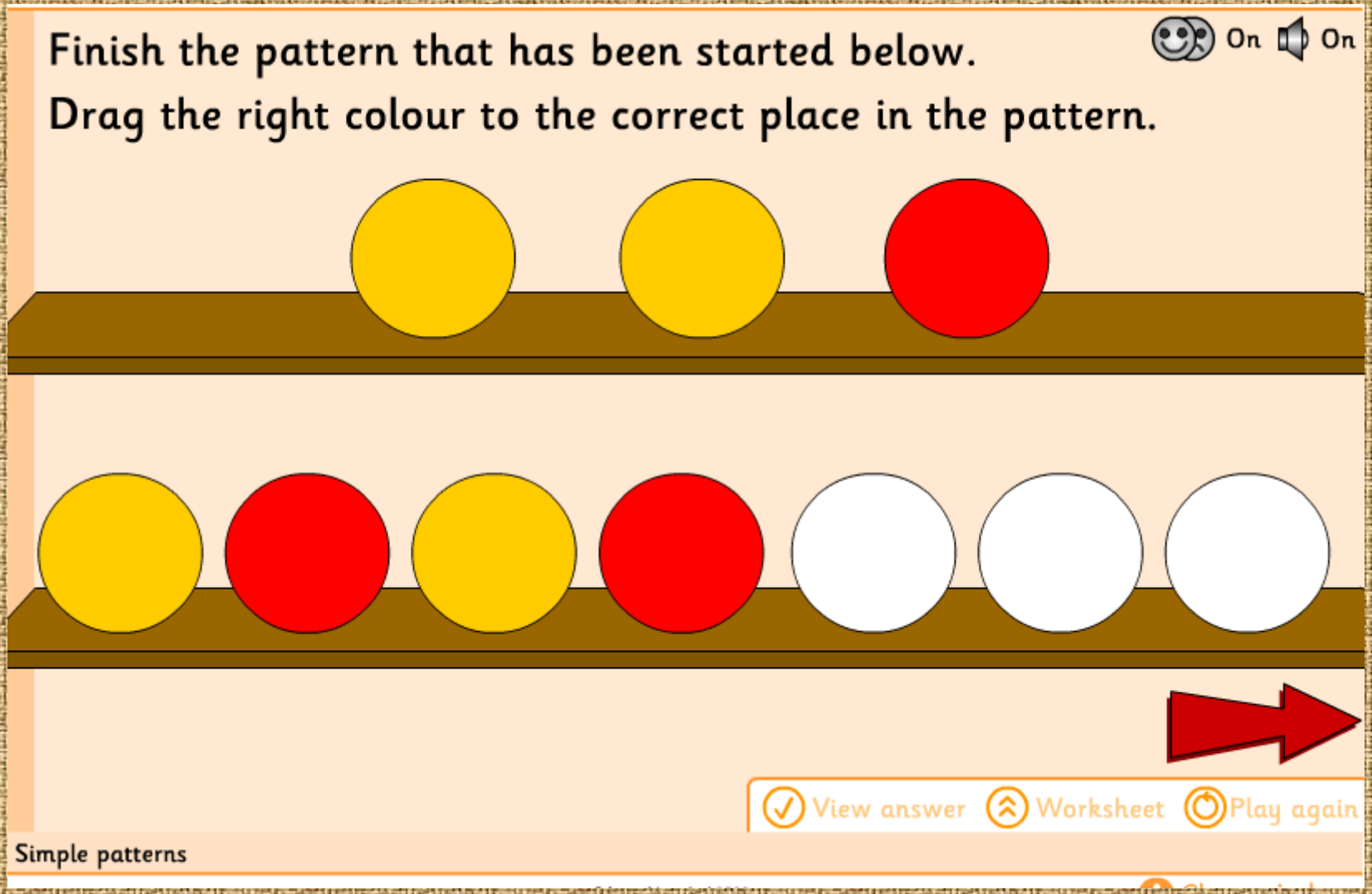

Mental Maths: Find one less

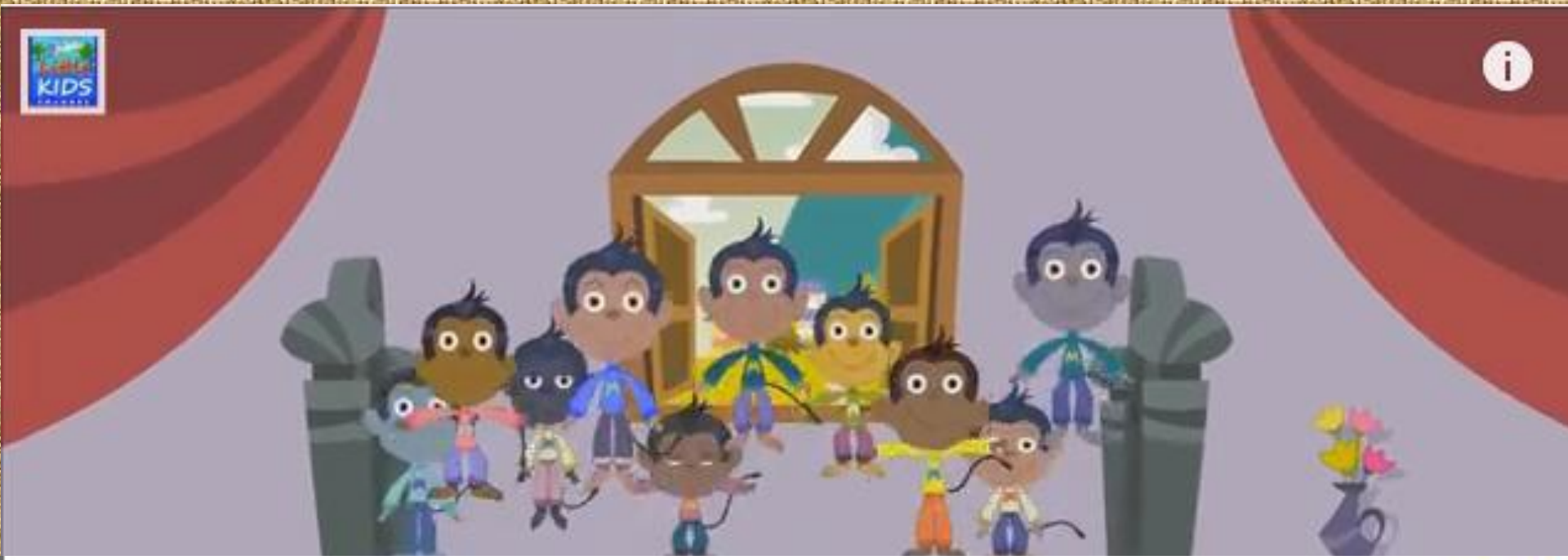

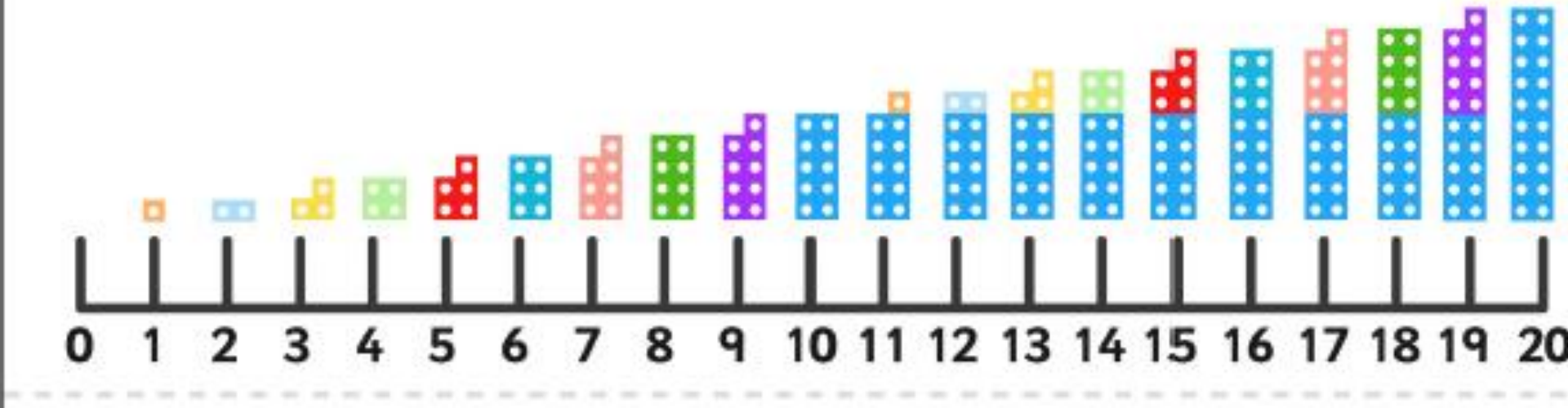

Mental Maths-2/3d shape matching click on the picture

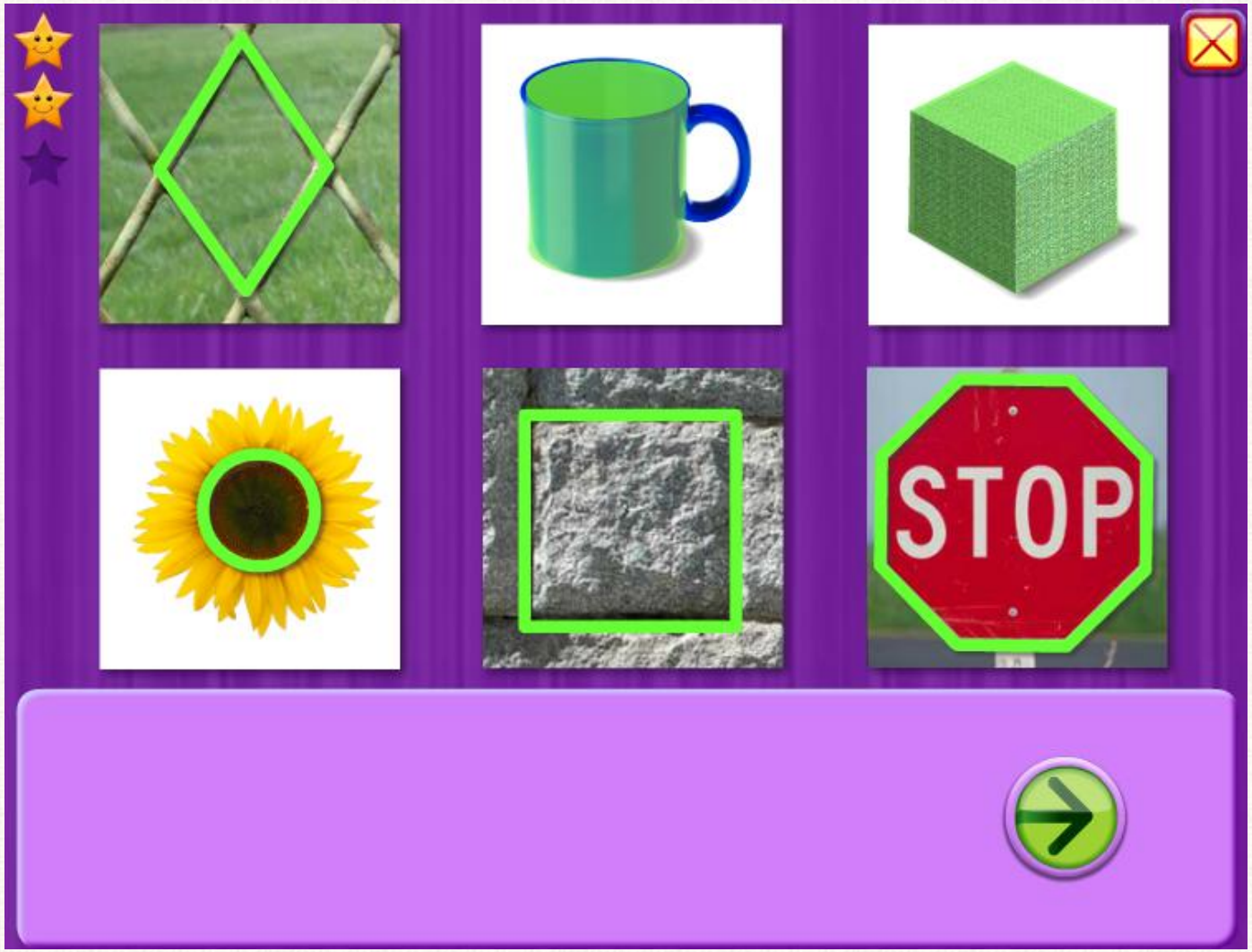

twinkl
Quality Standard Approved

Mental Maths-

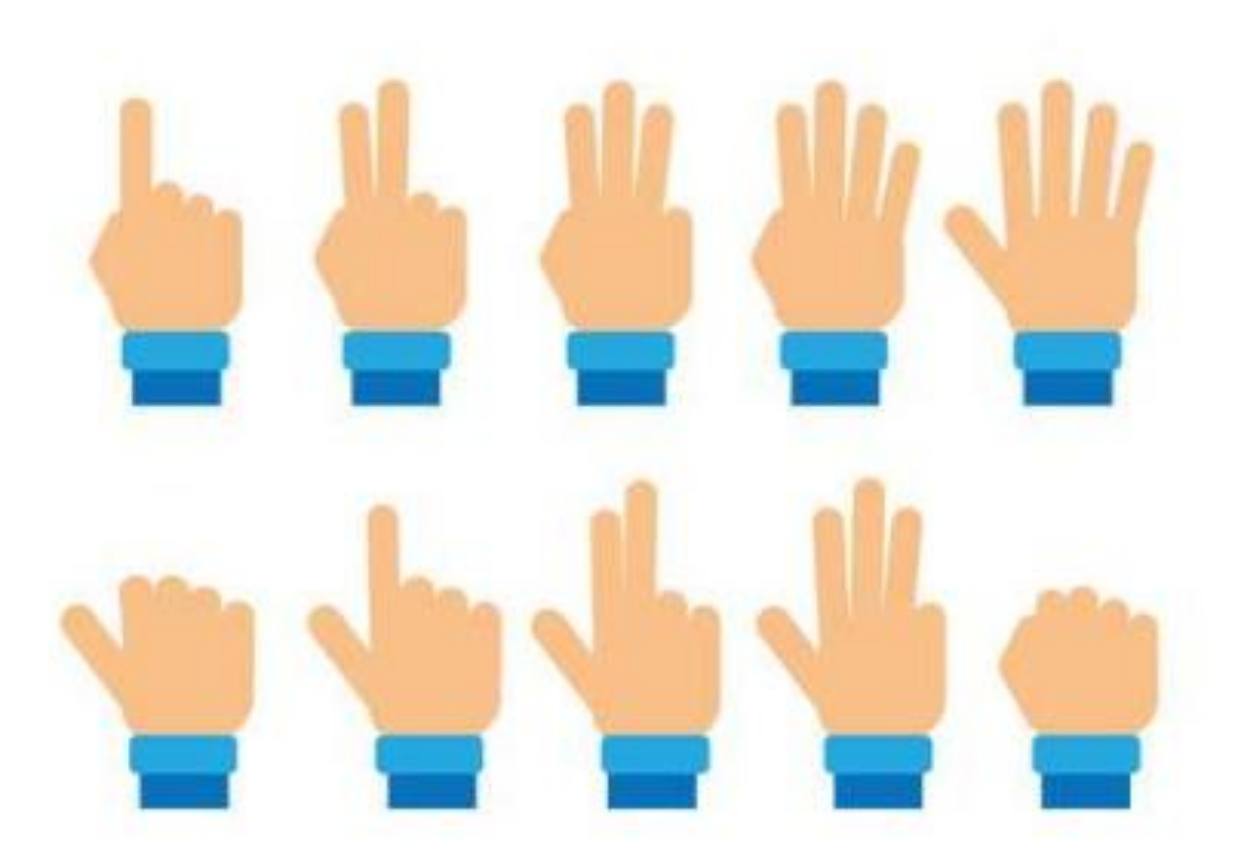

Listen to the number and show that amount on your fingers.

Can you guess the 3D shape?.....

Look through the keyhole and see if you can guess the shape. Click the eye to see if you are correct.

exit

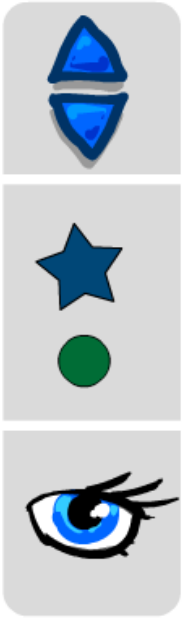

next

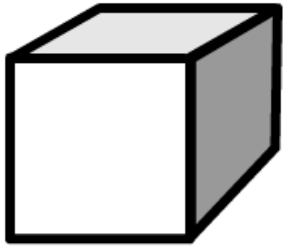

cube

(c) J. Barrett, 2004